Alkynes & Intro to Synthesis

1. Give the IUPAC name for the following compounds:

a.)

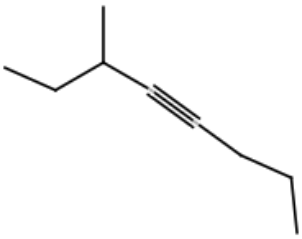

b.)

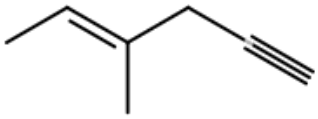

c.)

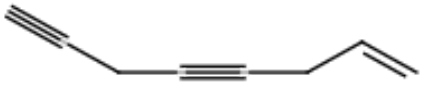

2. Propose reagents that would give the following products:

a.)

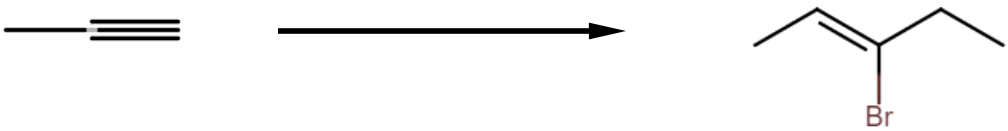

b.)

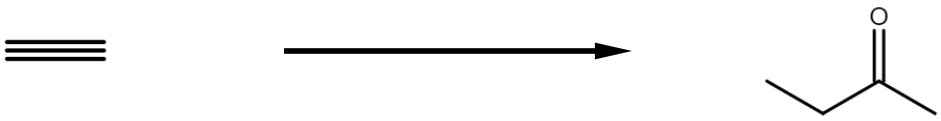

3. Predict what the following reactants or products are based on the reagents used:

a.)

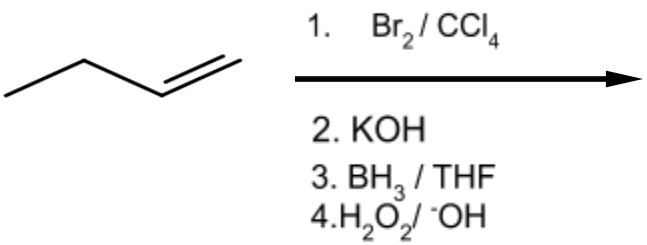

b.)

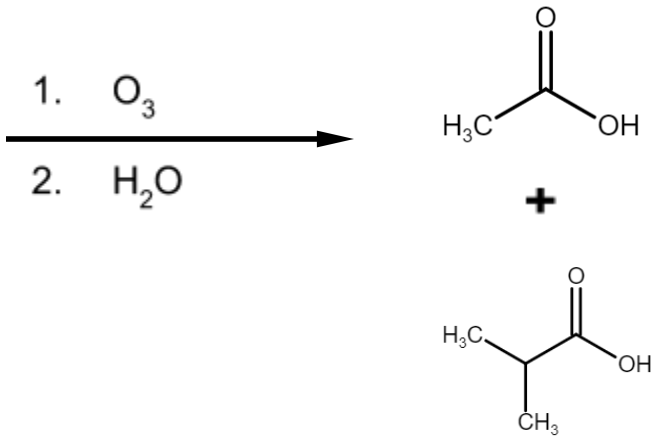

4.

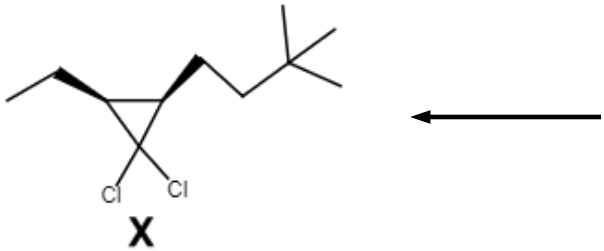

Use retrosynthesis to design a step-by-step synthetic pathway to produce compound **X** from 1-butyne:

Alkynes & Intro to Synthesis Solutions

1. Give the IUPAC name for the following compounds:

a.)

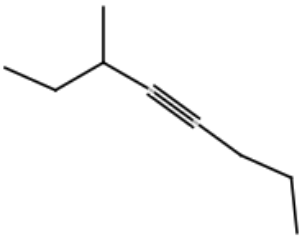

3-methyl-4-octyne

b.)

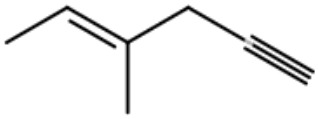

(Z)-4-methyl-4-hexen-1-yne

c.)

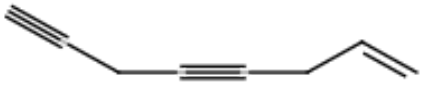

1-octen-4,7-diyne

2. Propose reagents that would give the following products:

a.)

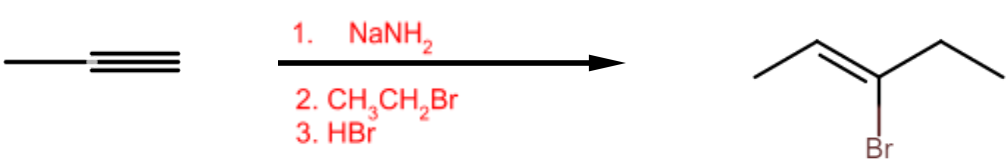

b.)

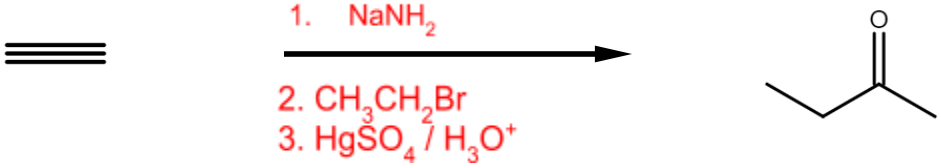

3. Predict what the following reactants or products are based on the reagents used:

a.)

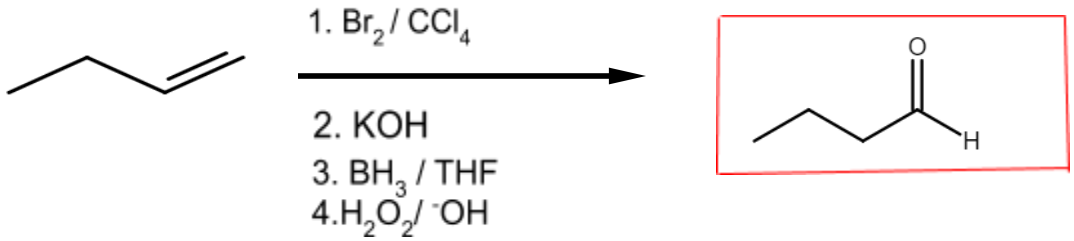

b.)

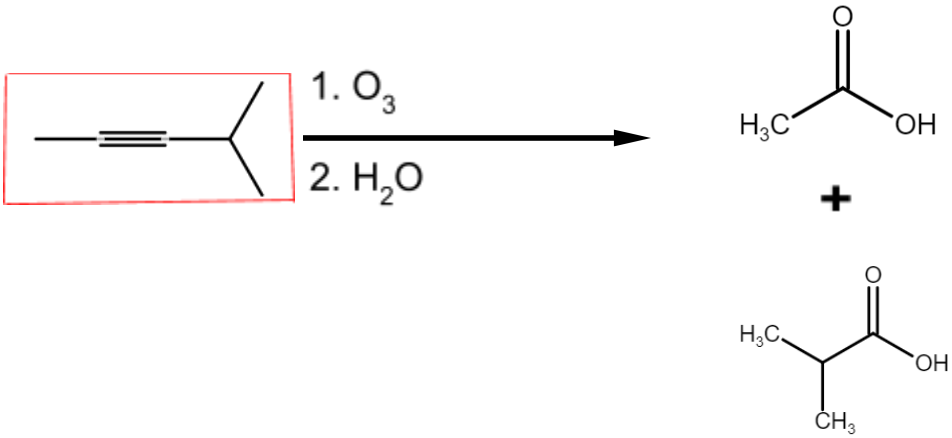

4.

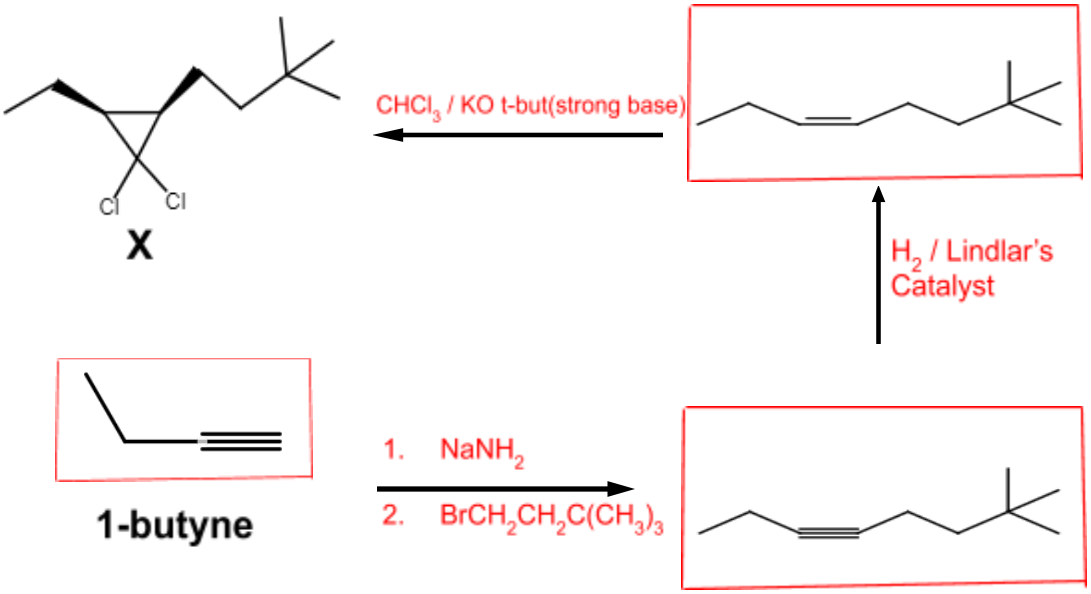

Use retrosynthesis to design a step-by-step synthetic pathway to produce compound **X** from 1-butyne: